NAME _____ DATE _____

ADDITIONS

Solve the facts by recording make ten solutions with number bonds. Then draw a line connecting each one with the number sentence showing how you added the remaining ones to ten.

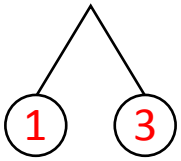

Example:

9 + 4

10 + 3

Do the following same as above given in the example.

1) 6 + 5

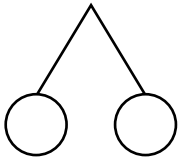

10 + 5

2) 8 + 4

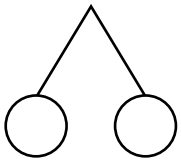

10 + 1

3) 7 + 6

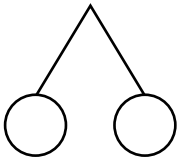

10 + 2

4) 8 + 6

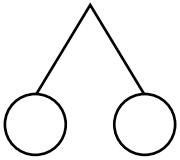

10 + 3

5) 7 + 8

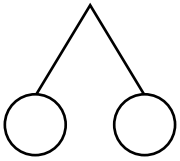

10 + 4

edubuzzkids.com © 2015. All Rights Reserved.